SchoolOnline

Maths Paper

Name: _____

Year: _____

1 Here is a list of numbers.

5 6 1 3 5 5 8 4 2 2

a) Work out the median.

Answer

(2)

(b) Work out the mean.

Answer

(2)

(Total 4 marks)

2

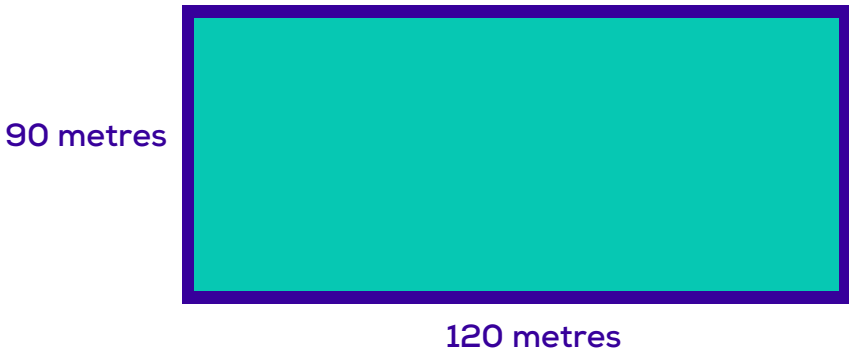

Here is a rectangular school playing field.

Not drawn accurately.

(a) The field is to have a new fence around the perimeter.
Work out the perimeter of the field.

Answer

(2)

(b) The field is covered with turf. The cost of the turf is £4.15 per square metre. Work out the total cost.
Give your answer to the nearest £1000

Answer

(4)

(Total 6 marks)

3 A smoothie recipe uses banana, kiwi and yoghurt in the ratio 4 : 1 : 3 by weight.

(a) A smoothie is made using 280 g of banana.
How much kiwi and yoghurt are needed?

Kiwi g

Yoghurt g

(3)

(b) Each smoothie costs 72p to make.

The smoothies are sold at the school fayre.

The school wants to make at least 30% profit on each smoothie.
Work out the cheapest selling price to do this.

Answer

(4)

(Total 7 marks)

4 Green paint is made by mixing yellow paint and blue paint in the ratio 5 : 1

- Yellow paint costs £ 5.60 per litre.
- Blue paint costs £ 6.20 per litre.

Work out the cost of 24 litres of green paint.

Answer £

(Total 5 marks)

5 Rob is going to drive 130 miles from Hull to Liverpool.
There are road works for 25 miles of the journey.
He assumes his average speed will be :

- 50 mph where there are road works
- 70 mph for the rest of the journey.

(a) Using his assumptions, work out his journey time.

Answer

(4)

(b) Rob's assumptions about his average speeds are too high. How does this affect his journey time?

(1)

Answer

(Total 5 marks)

6

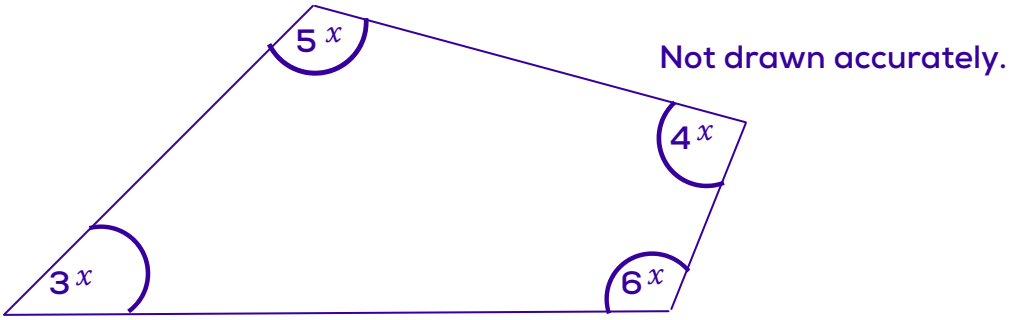

Work out the value of x

Answer degrees

(Total 3 marks)

7

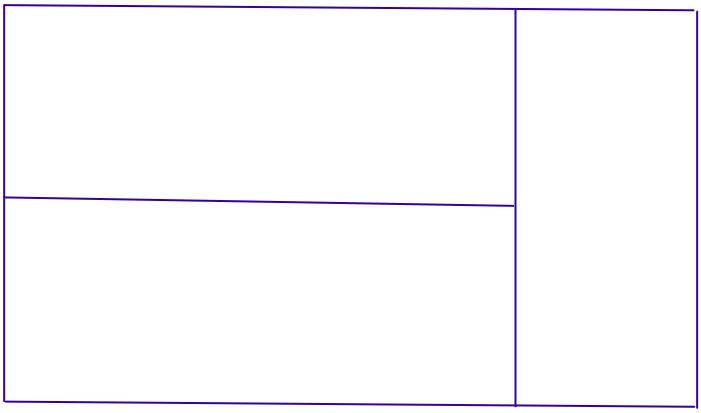

A large rectangle is made by joining three identical small rectangles as shown.

Not drawn accurately.

The perimeter of one small rectangle is 15cm.

Work out the perimeter of the large rectangle.

Answer = cm

(Total 4 marks)

8

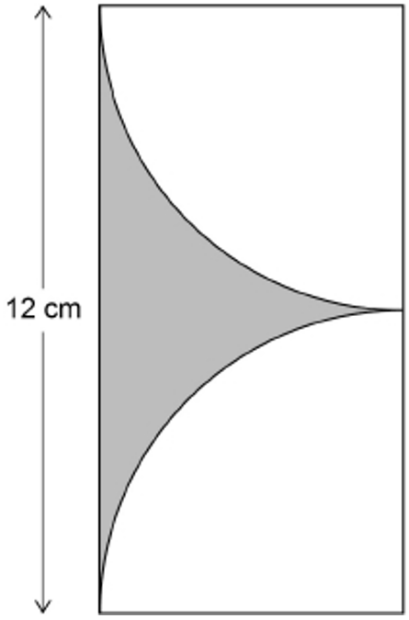

Two identical quarter circles are cut from a rectangle as shown.

Not drawn accurately.

Work out the shaded area.

Answer = cm^2

(Total 4 marks)

END OF QUESTIONS